Percentages (1)

Shade the stated percentage of each square.

Name _____

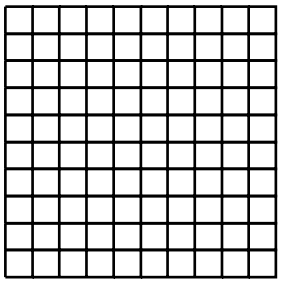

85%

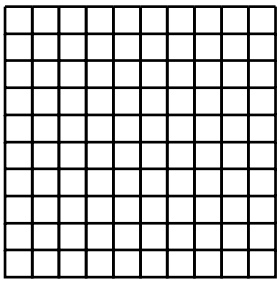

20%

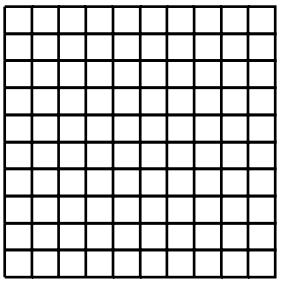

89%

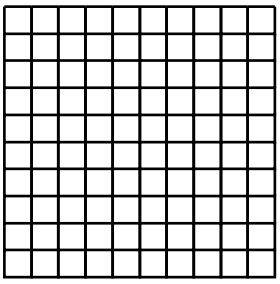

25%

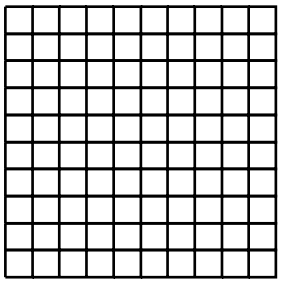

41%

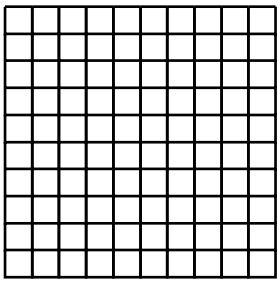

19%

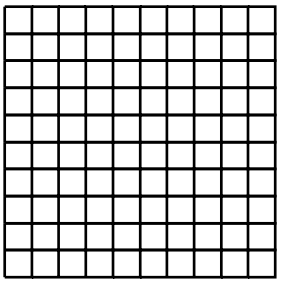

49%

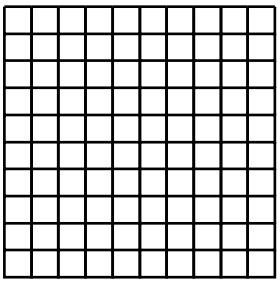

77%

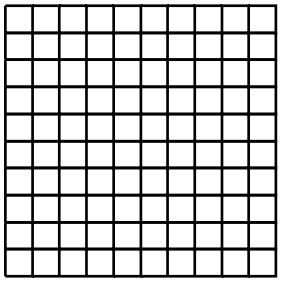

73%

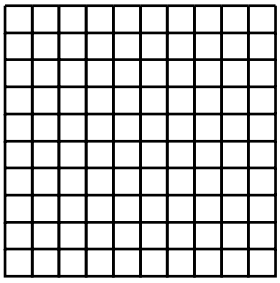

83%

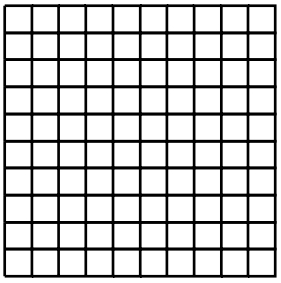

7%

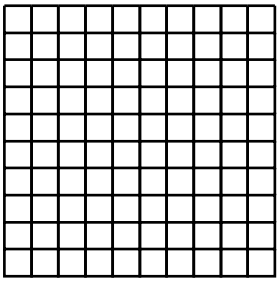

40%

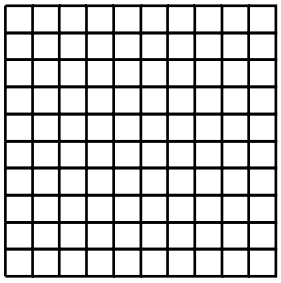

27%

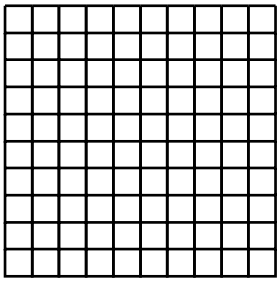

39%

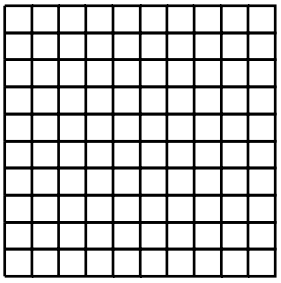

98%

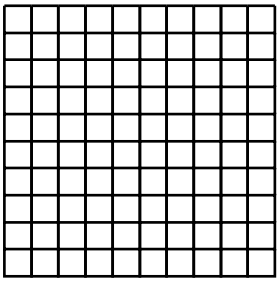

52%