Percentages (1)

Shade the stated percentage of each square.

Name _____

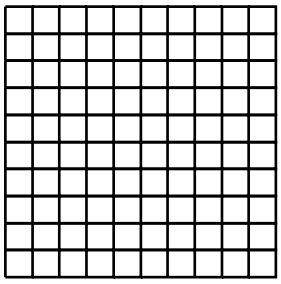

63%

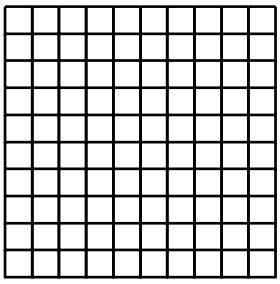

6%

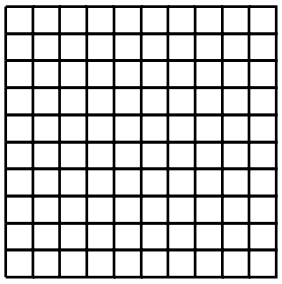

26%

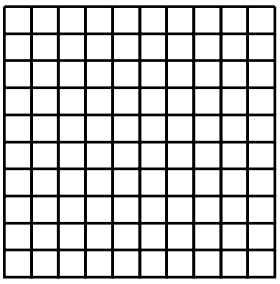

87%

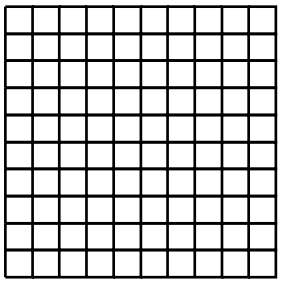

35%

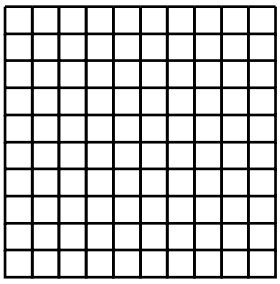

72%

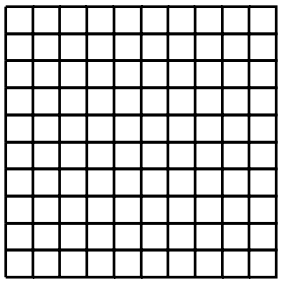

49%

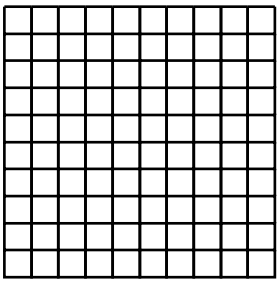

27%

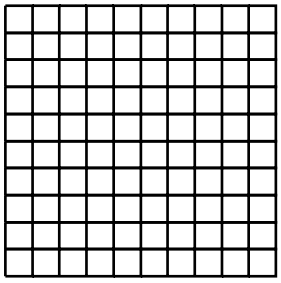

65%

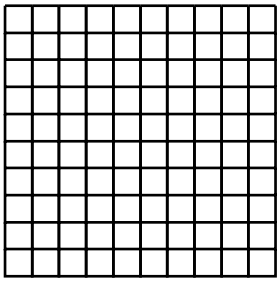

75%

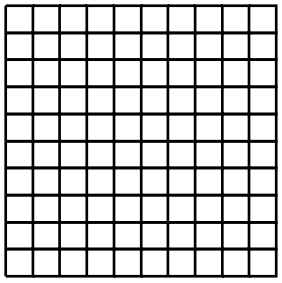

64%

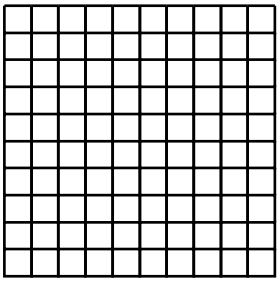

32%

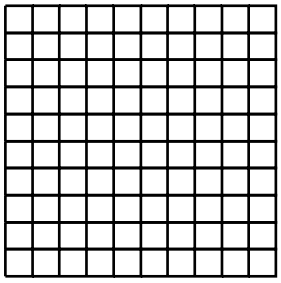

48%

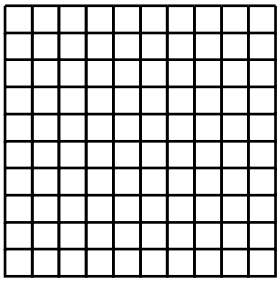

55%

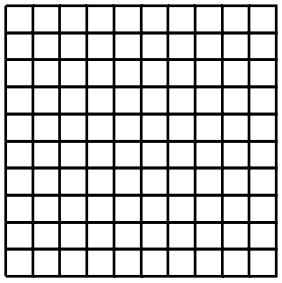

69%

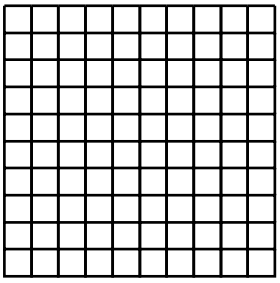

24%