Percentages (1)

Shade the stated percentage of each square.

Name _____

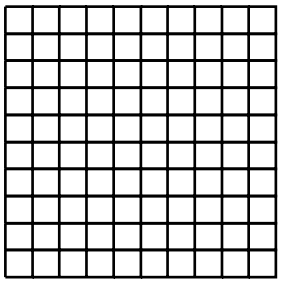

75%

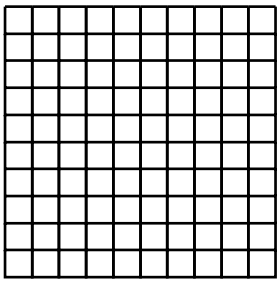

35%

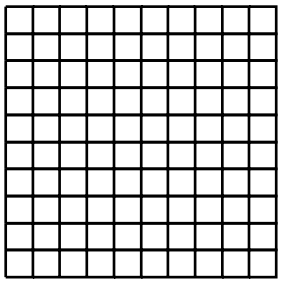

25%

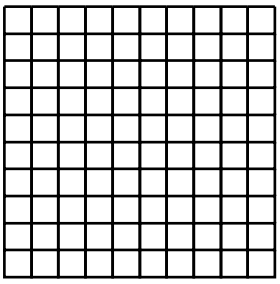

75%

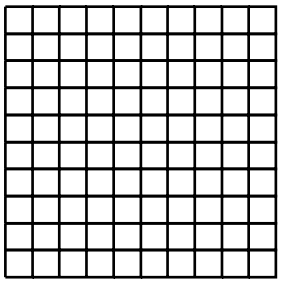

69%

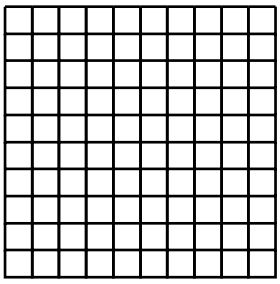

25%

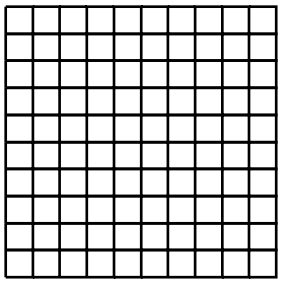

83%

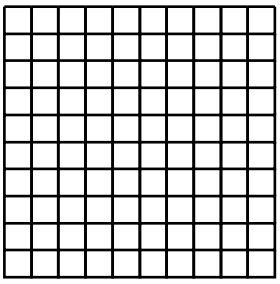

52%

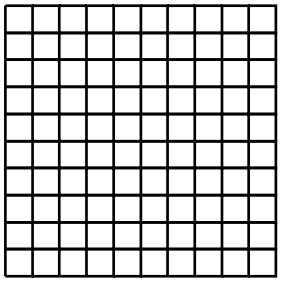

56%

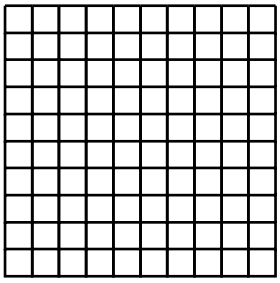

7%

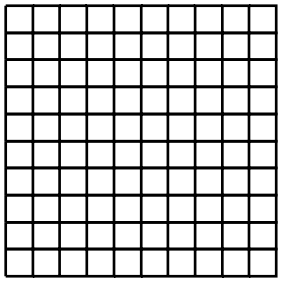

88%

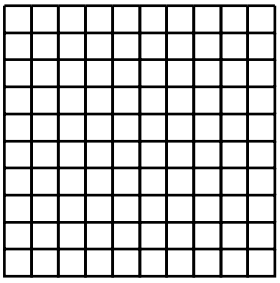

66%

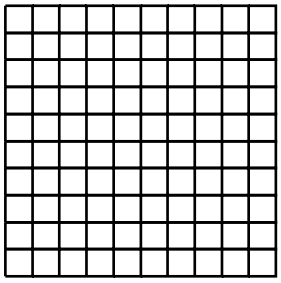

68%

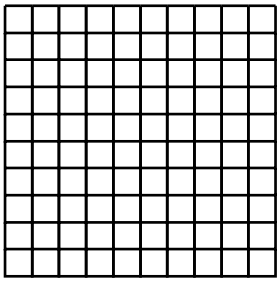

37%

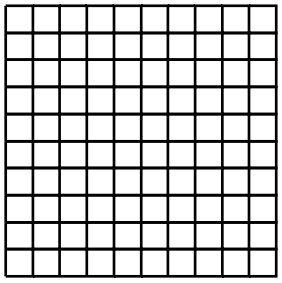

31%

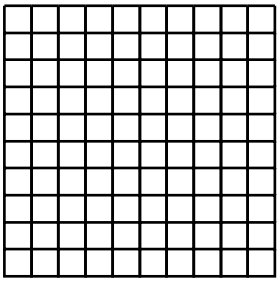

2%