Percentages (4)

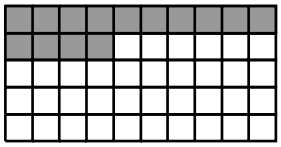

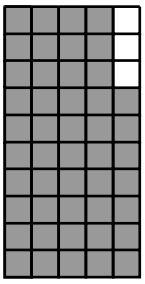

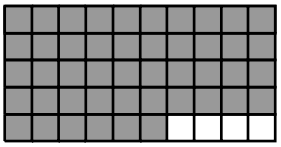

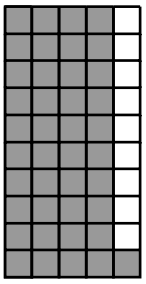

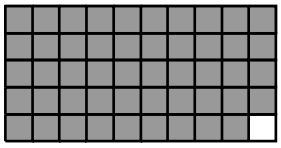

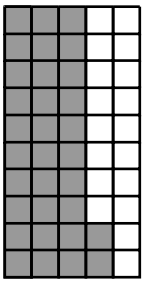

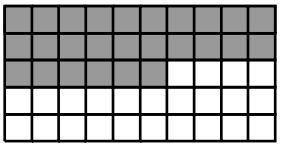

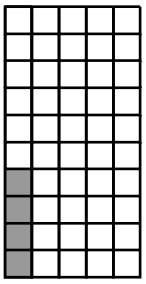

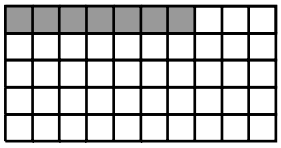

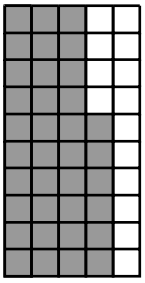

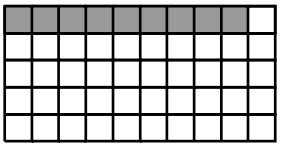

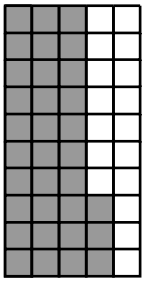

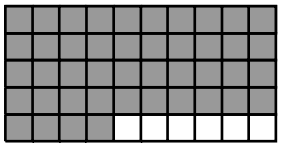

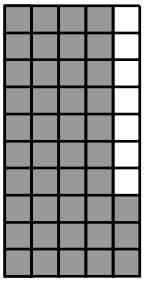

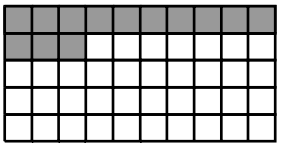

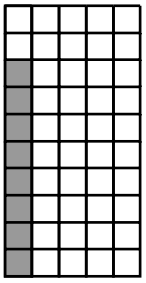

State the shaded percentage of each rectangle.

Name _____

Percentages (4)

State the shaded percentage of each rectangle.

Name _____

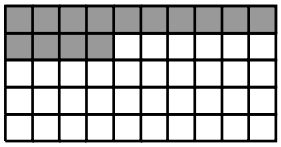

28%

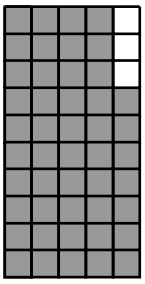

94%

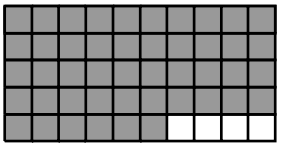

92%

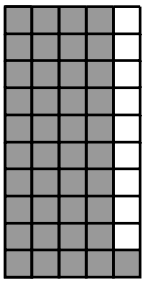

82%

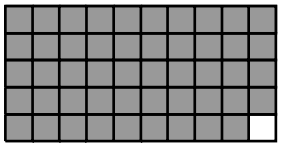

98%

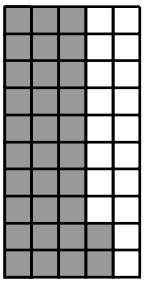

64%

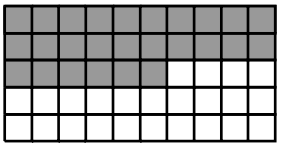

52%

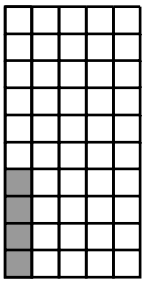

8%

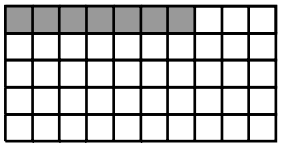

14%

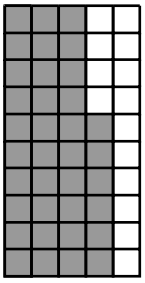

72%

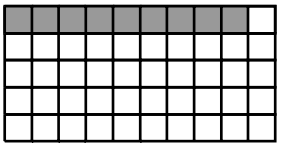

18%

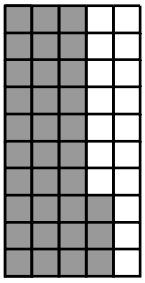

66%

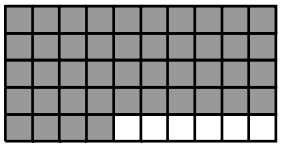

88%

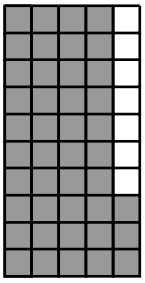

86%

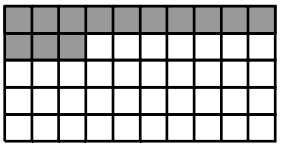

26%

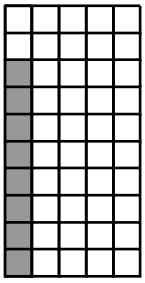

16%