Percentages (2)

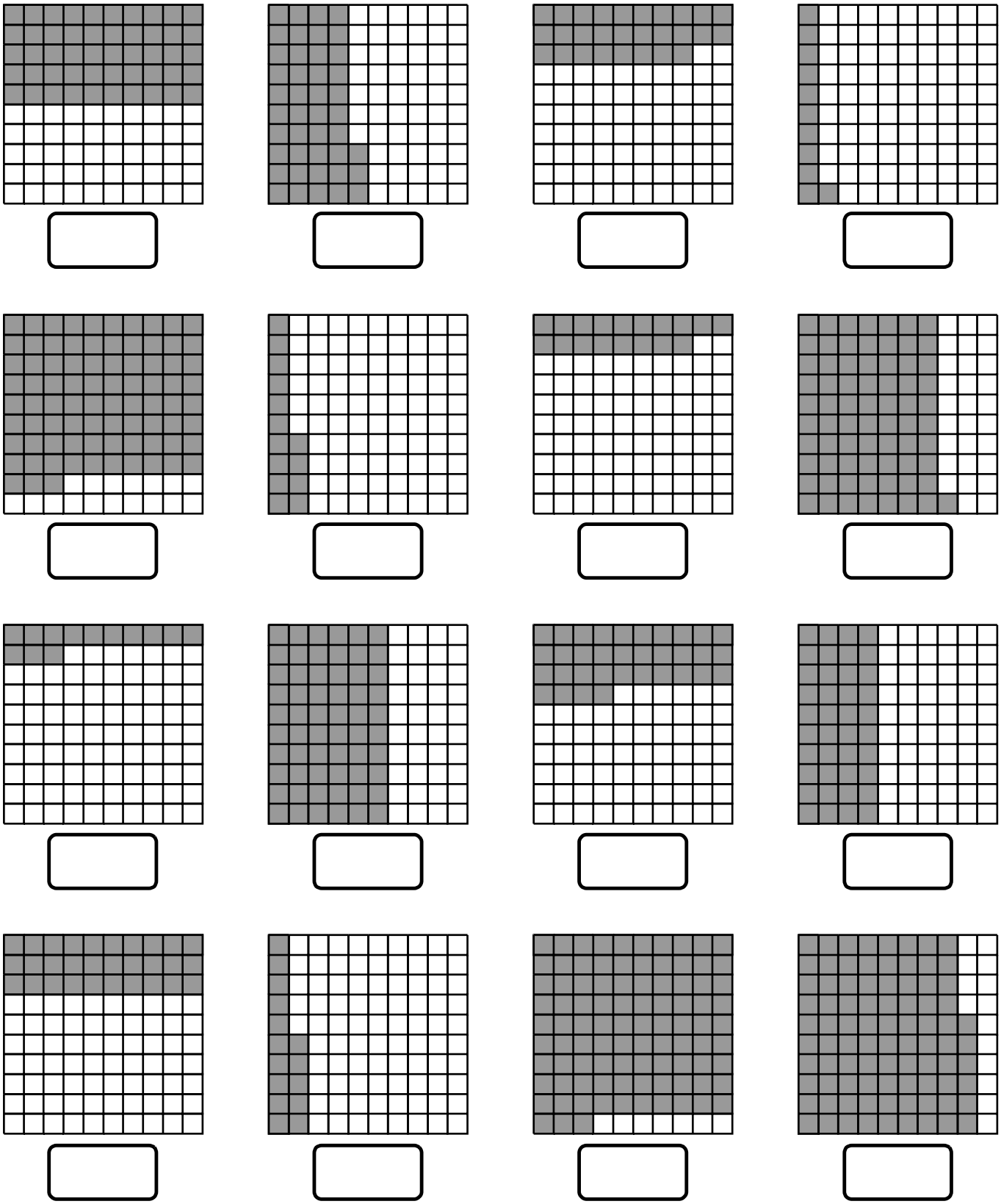

State the shaded percentage of each square.

Name _____

interactiveResources
www.interactive-resources.co.uk

Percentages (2)

State the shaded percentage of each square.

Name _____

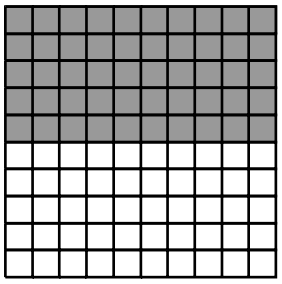

50%

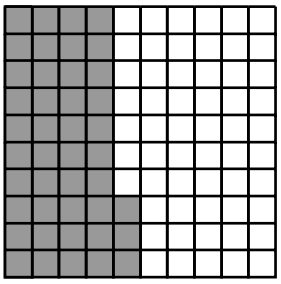

43%

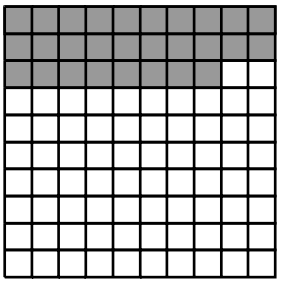

28%

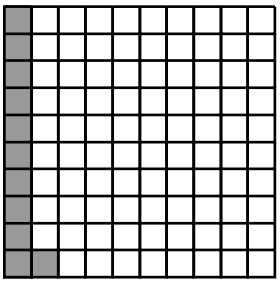

11%

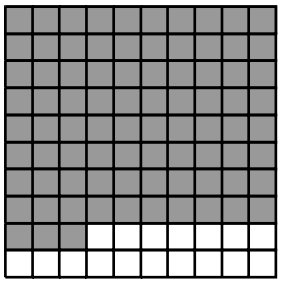

83%

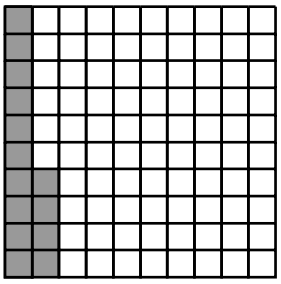

14%

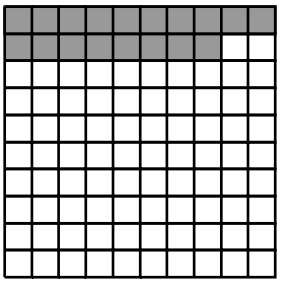

18%

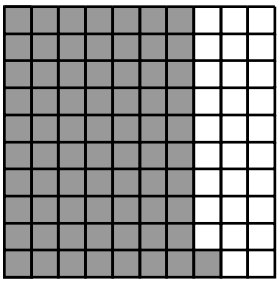

71%

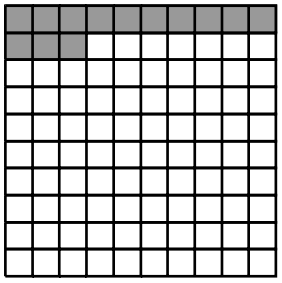

13%

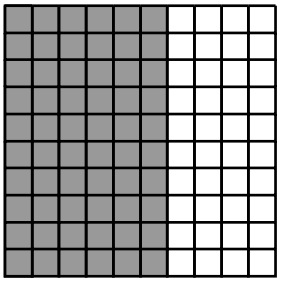

60%

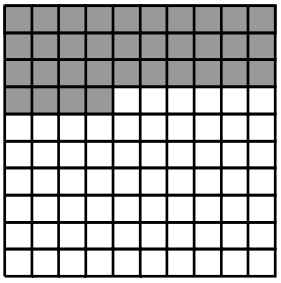

34%

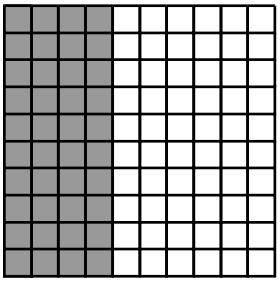

40%

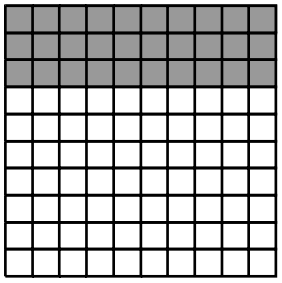

30%

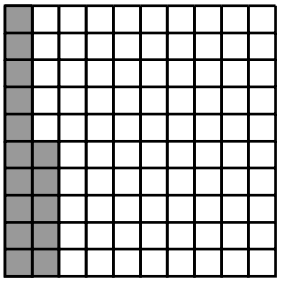

15%

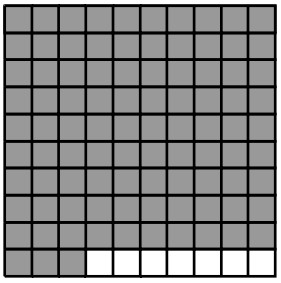

93%

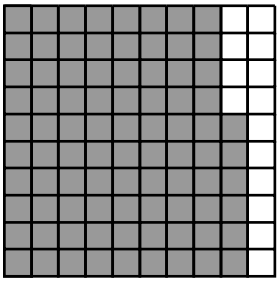

86%