Percentages (2)

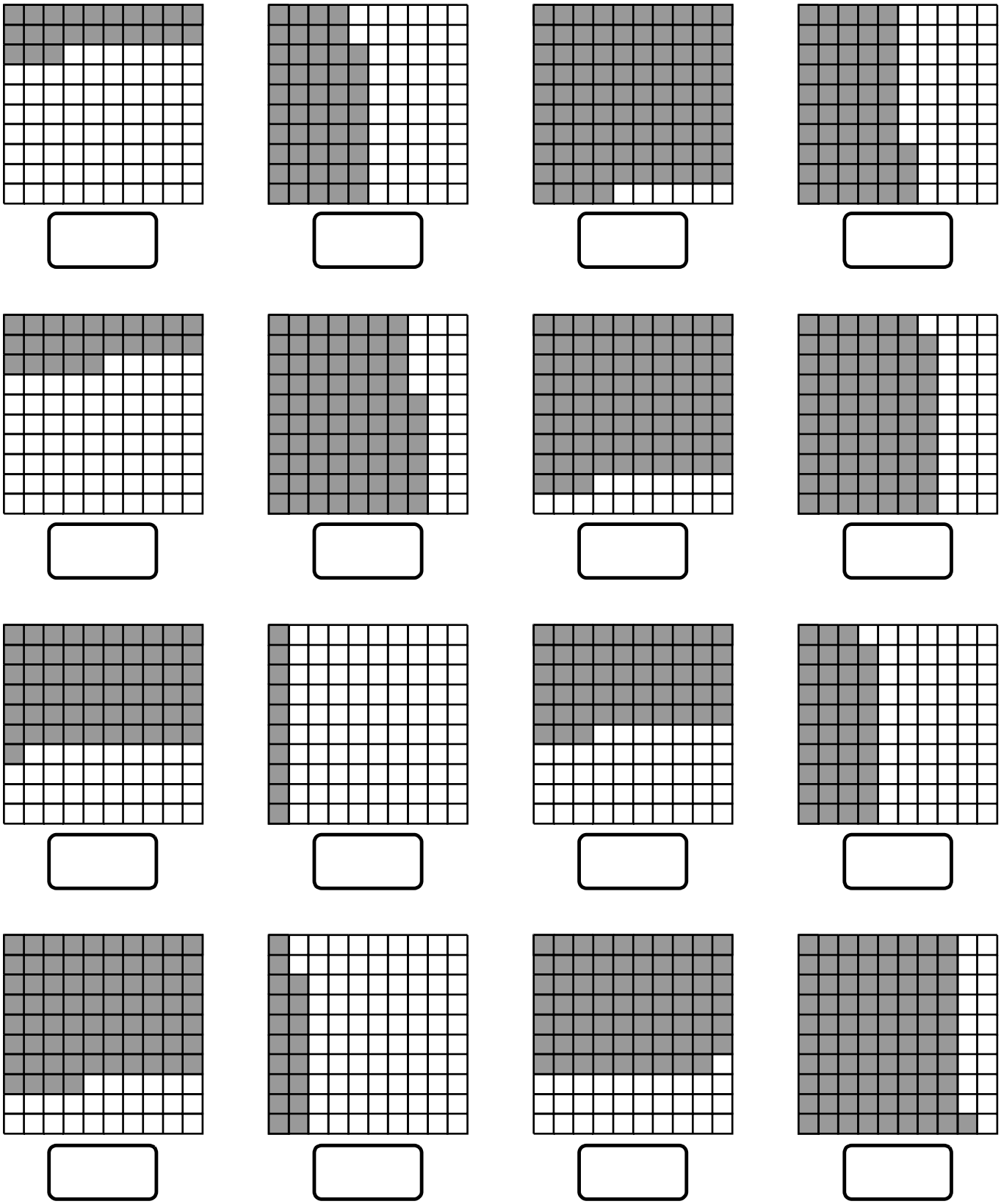

State the shaded percentage of each square.

Name _____

interactiveResources
www.interactive-resources.co.uk

Percentages (2)

State the shaded percentage of each square.

Name _____

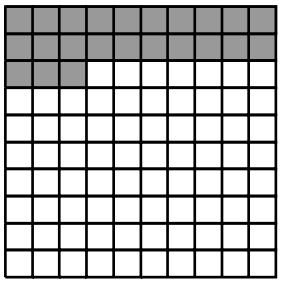

23%

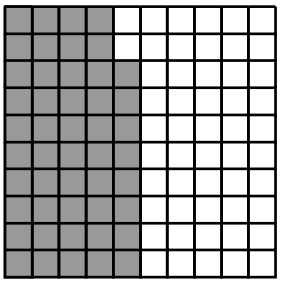

48%

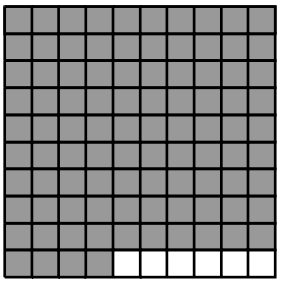

94%

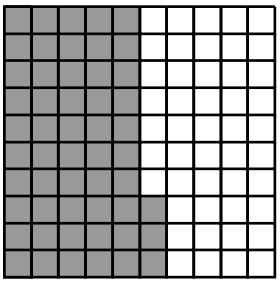

53%

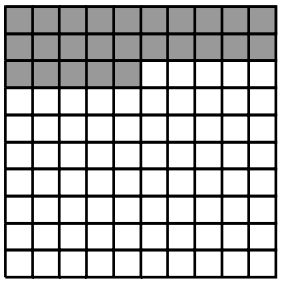

25%

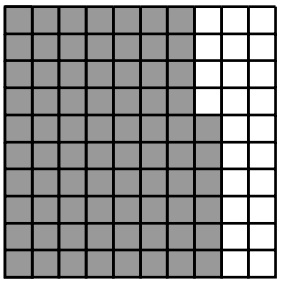

76%

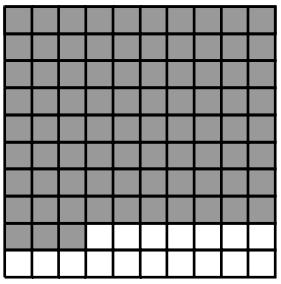

83%

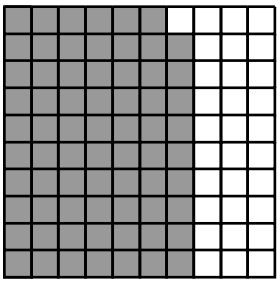

69%

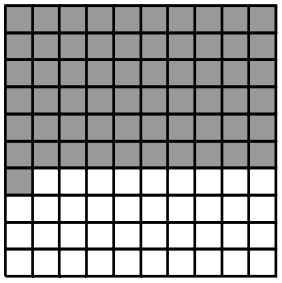

61%

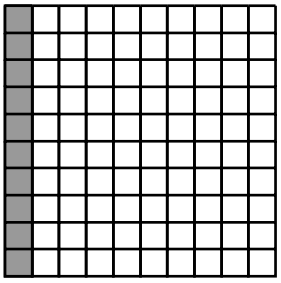

10%

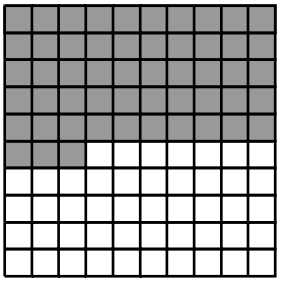

53%

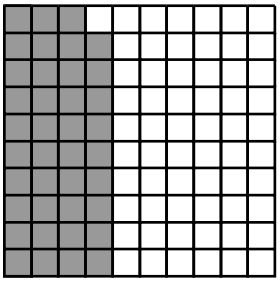

39%

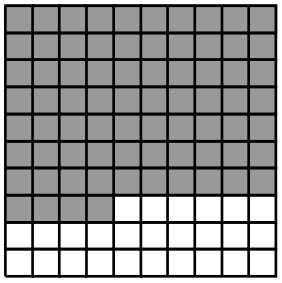

74%

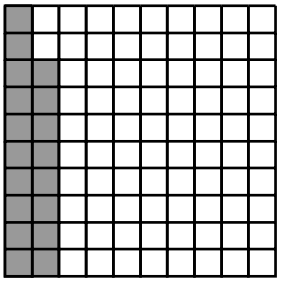

18%

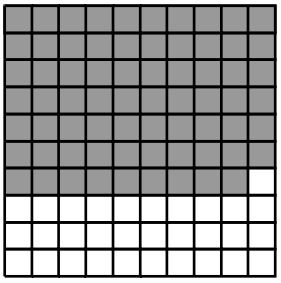

69%

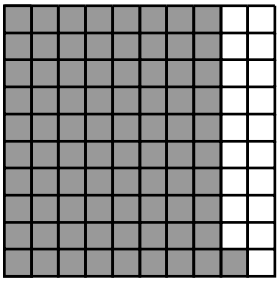

81%