Percentages (2)

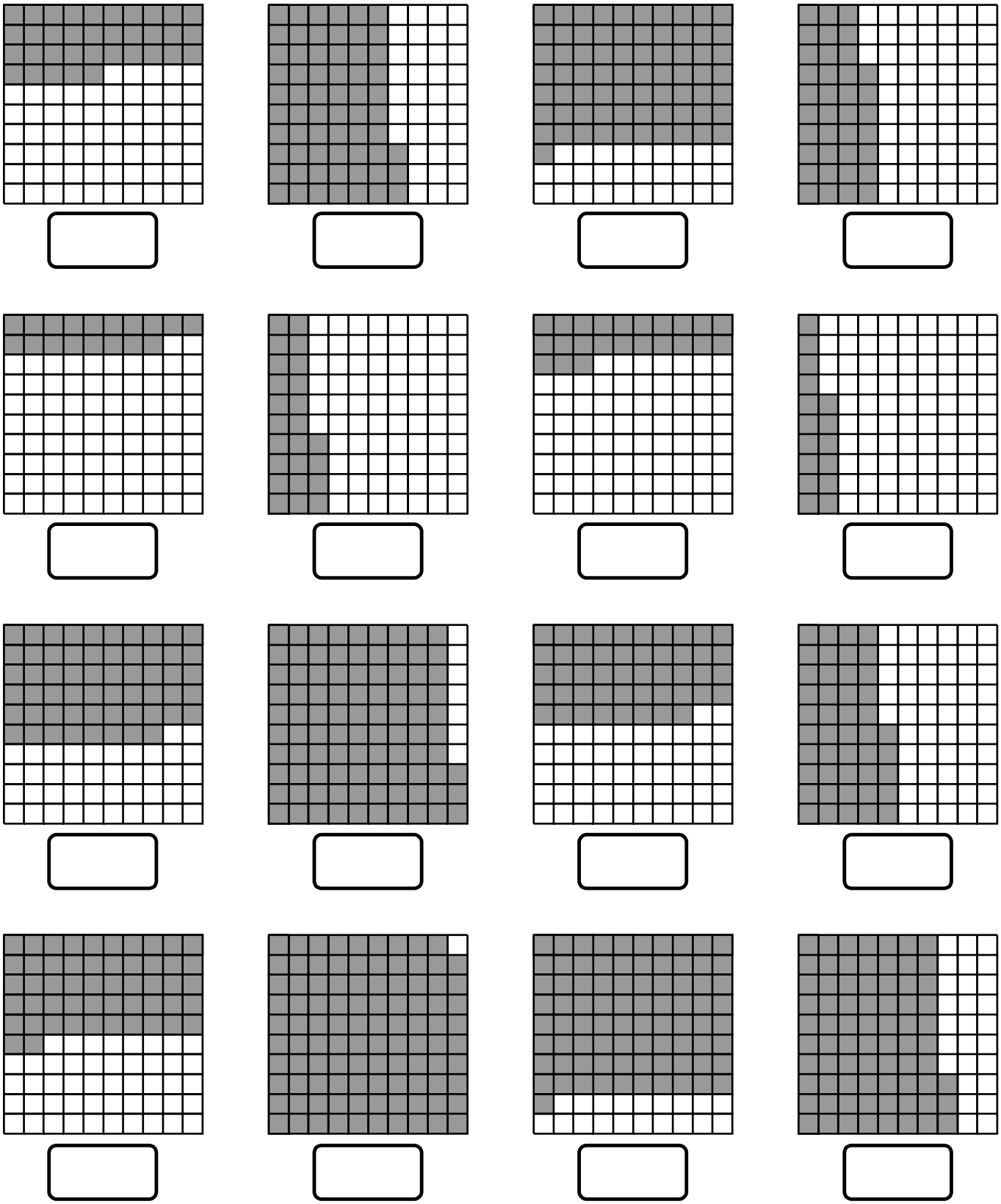

State the shaded percentage of each square.

Name _____

interactiveResources
www.interactive-resources.co.uk

Percentages (2)

State the shaded percentage of each square.

Name _____

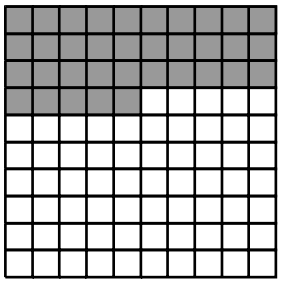

35%

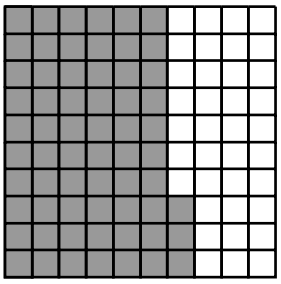

63%

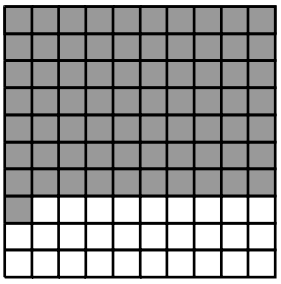

71%

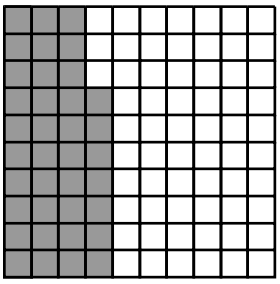

37%

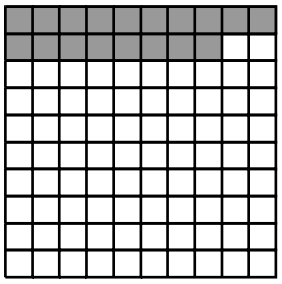

18%

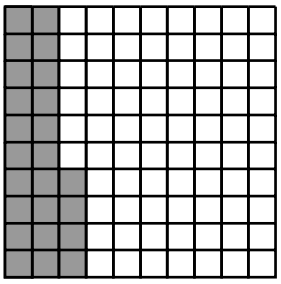

24%

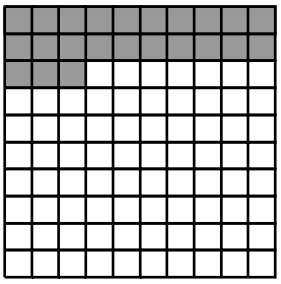

23%

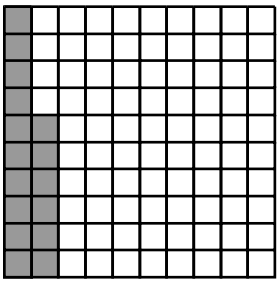

16%

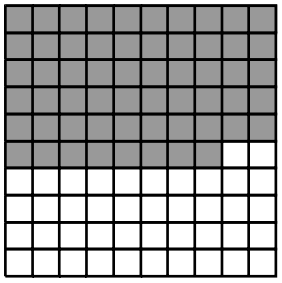

58%

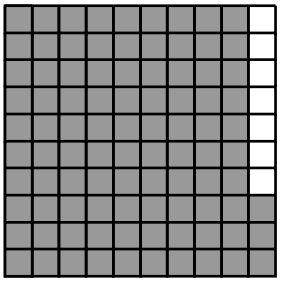

93%

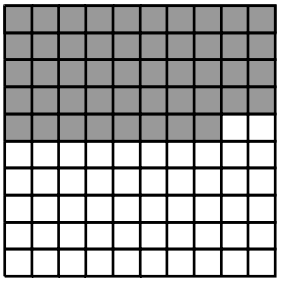

48%

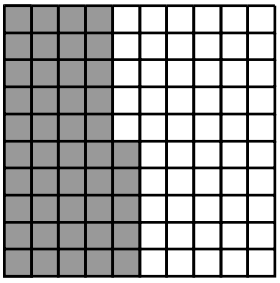

45%

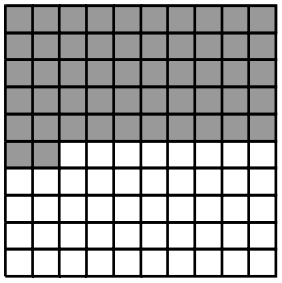

52%

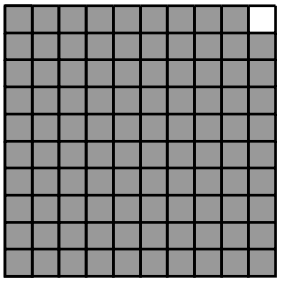

99%

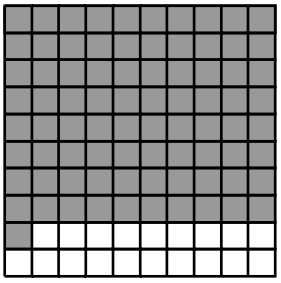

81%

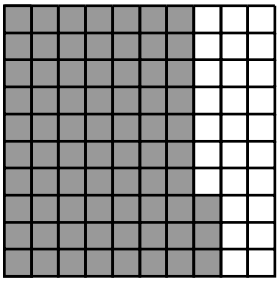

73%