Percentages (2)

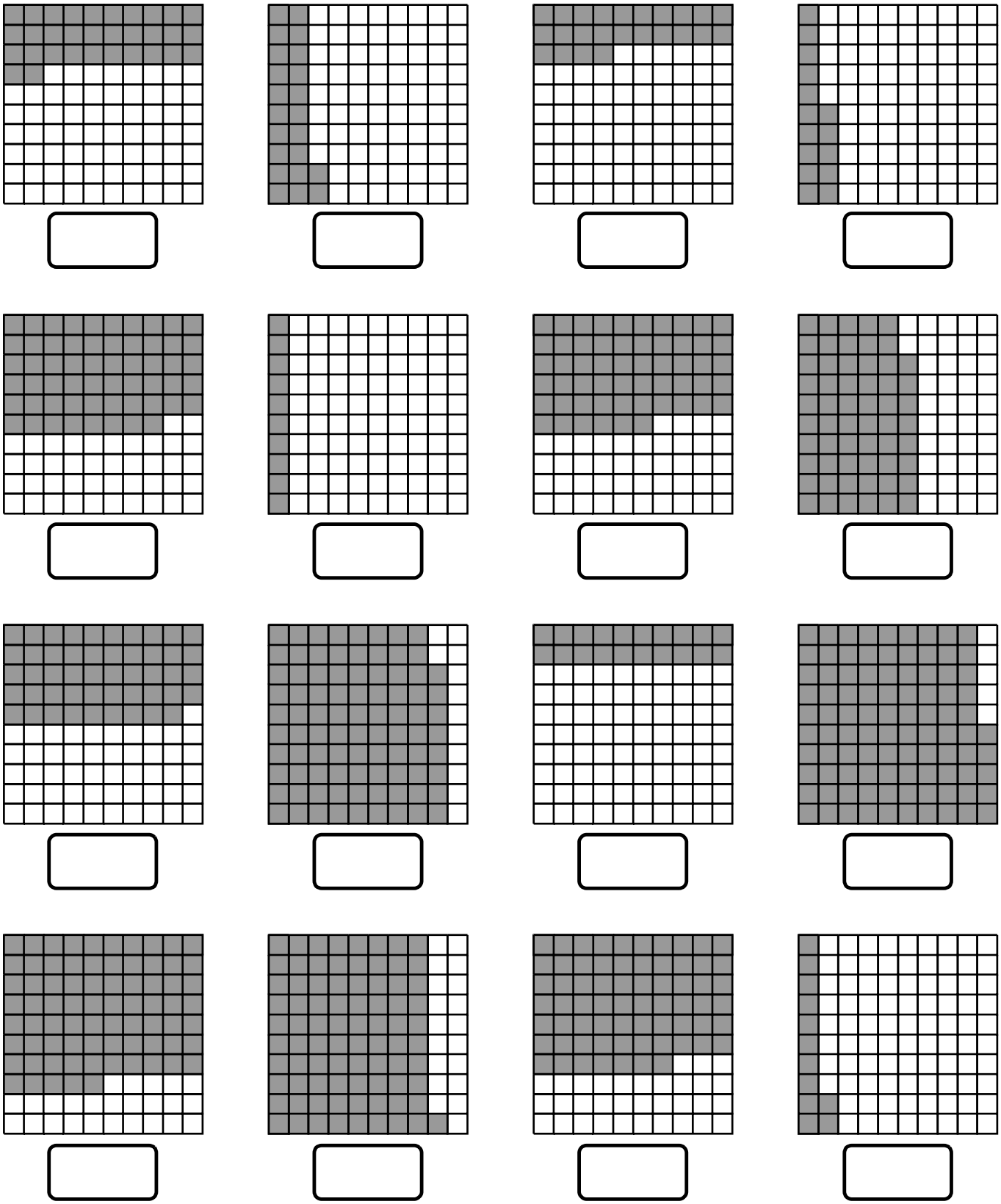

State the shaded percentage of each square.

Name _____

interactiveResources
www.interactive-resources.co.uk

Percentages (2)

State the shaded percentage of each square.

Name _____

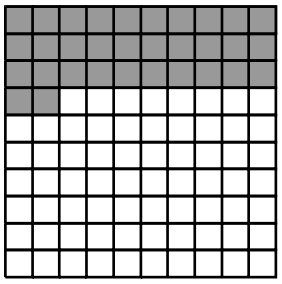

32%

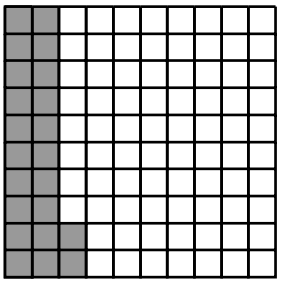

22%

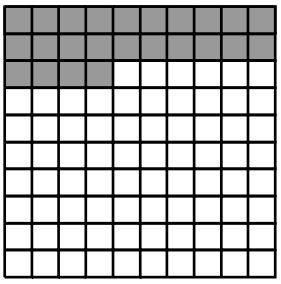

24%

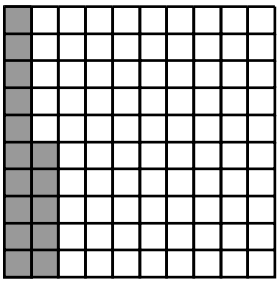

15%

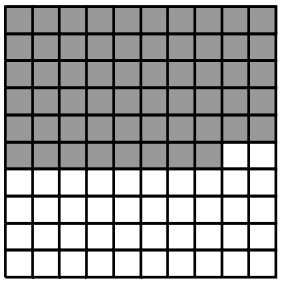

58%

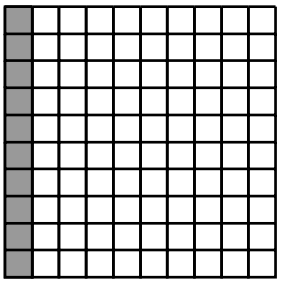

10%

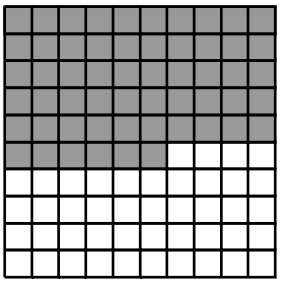

56%

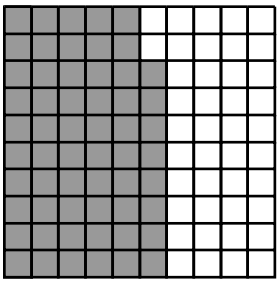

58%

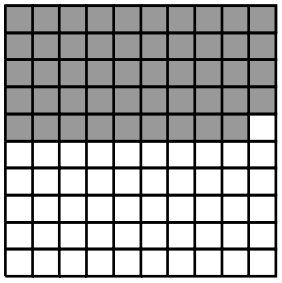

49%

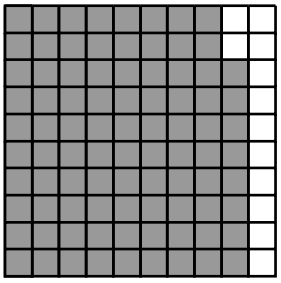

88%

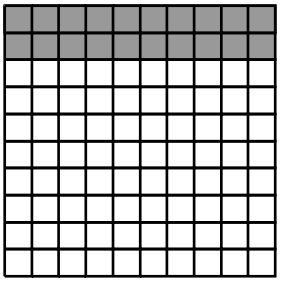

20%

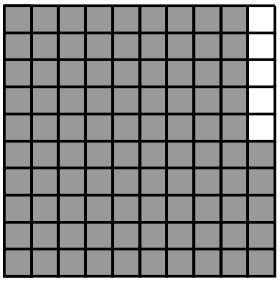

95%

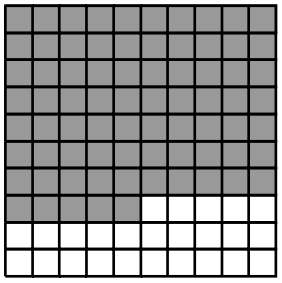

75%

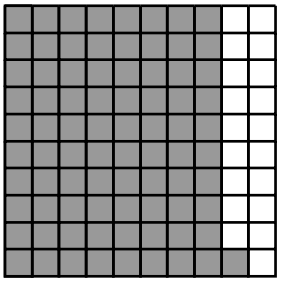

81%

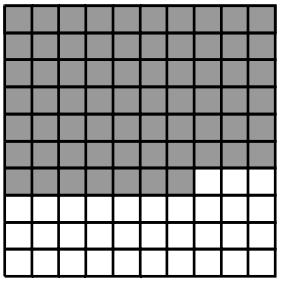

67%

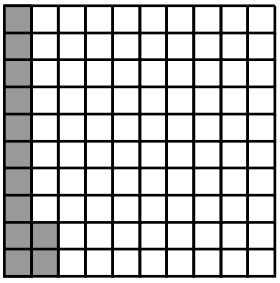

12%