Mystery Money Grid

Can you work out what the missing coins are?

	£0.27	£0.24	£0.62	£0.64	£0.35	£0.53
£0.34		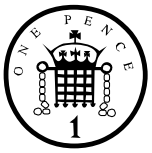	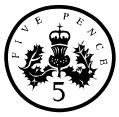	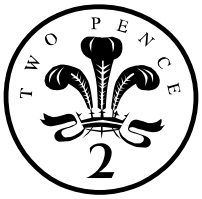	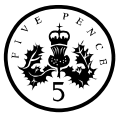	
£0.63	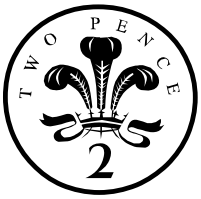	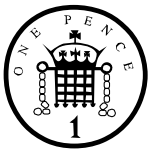		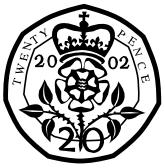		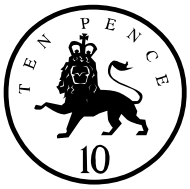
£0.48		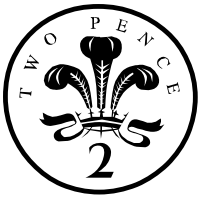	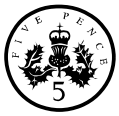	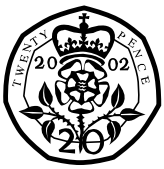	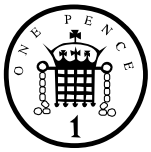	
£0.45	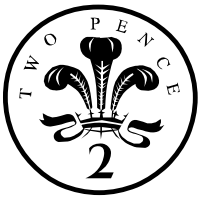		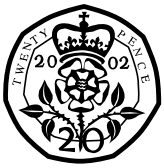	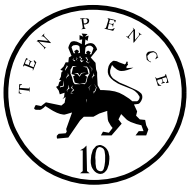		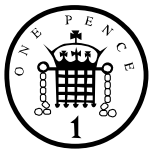
£0.15		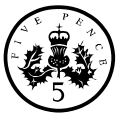		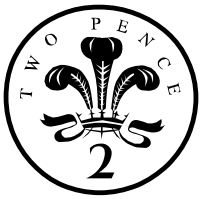	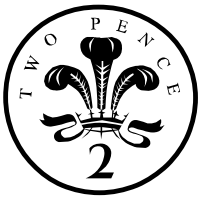	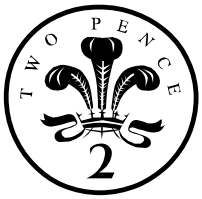
£0.60		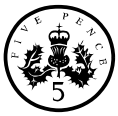	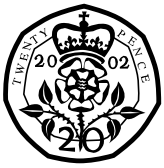		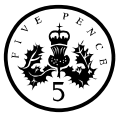	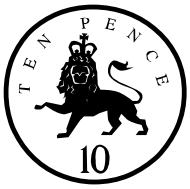

interactiveResources
www.interactive-resources.co.uk

Mystery Money Grid

Can you work out what the missing coins are?

	£0.27	£0.24	£0.62	£0.64	£0.35	£0.53
£0.34	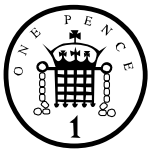	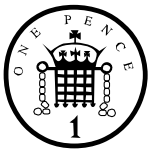	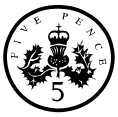	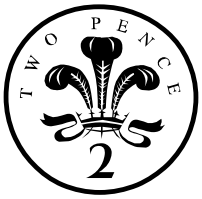	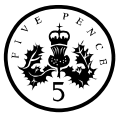	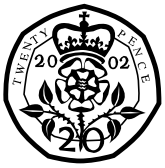
£0.63	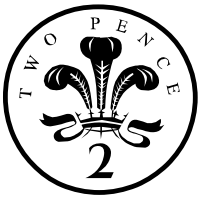	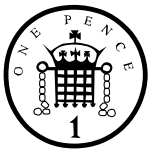	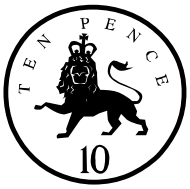	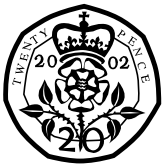	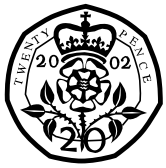	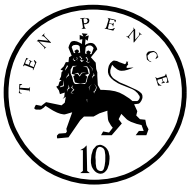
£0.48	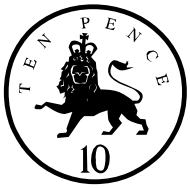	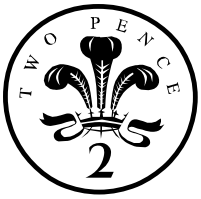	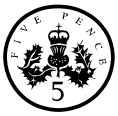	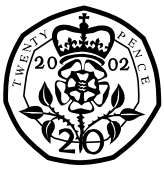	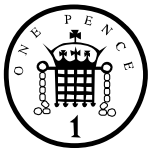	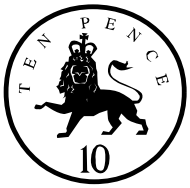
£0.45	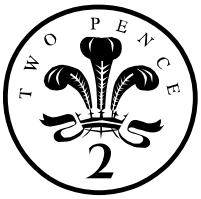	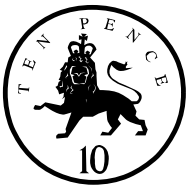	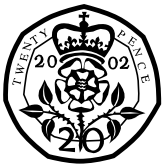	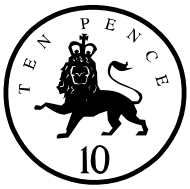	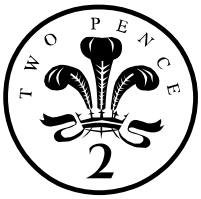	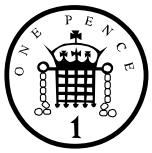
£0.15	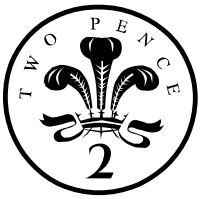	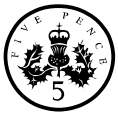	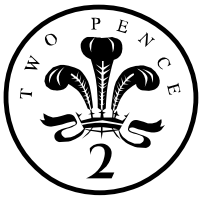	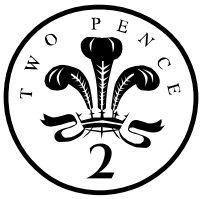	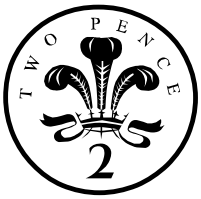	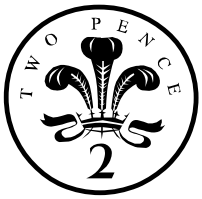
£0.60	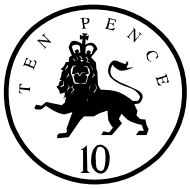	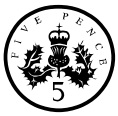	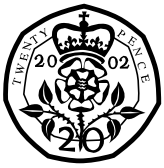	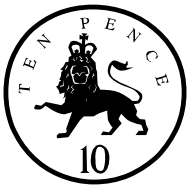	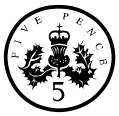	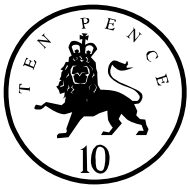

interactiveResources
www.interactive-resources.co.uk