Mystery Money Grid

Can you work out what the missing coins are?

	£0.28	£0.24	£0.30	£0.31	£0.23	£0.24
£0.27	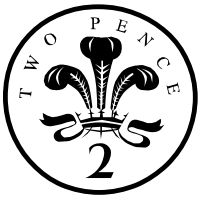	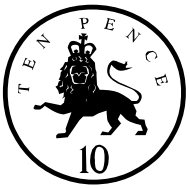			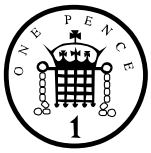	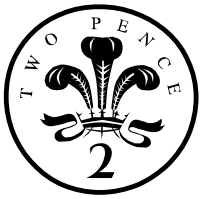
£0.38	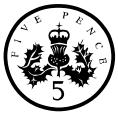		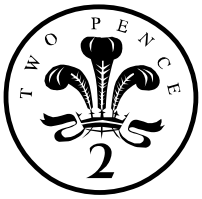		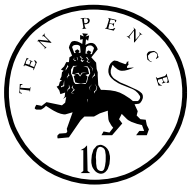	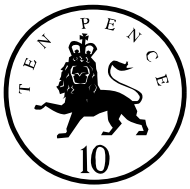
£0.23	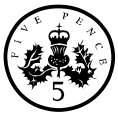	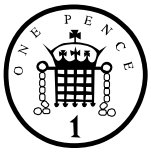	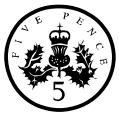		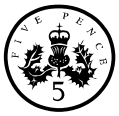	
£0.16	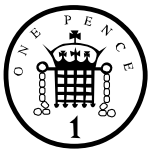			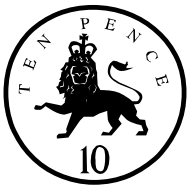	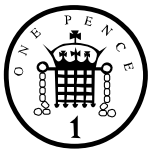	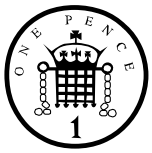
£0.36		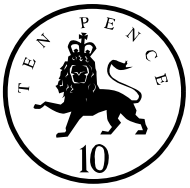	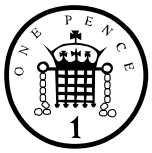	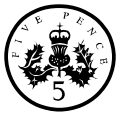	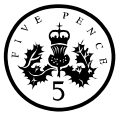	
£0.20	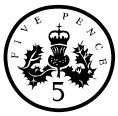	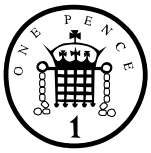		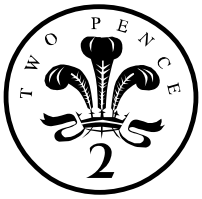	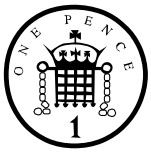	

interactiveResources
www.interactive-resources.co.uk

Mystery Money Grid

Can you work out what the missing coins are?

	£0.28	£0.24	£0.30	£0.31	£0.23	£0.24
£0.27	TWO PENCE 2	TEN PENCE 10	TEN PENCE 10	TWO PENCE 2	ONE PENCE 1	TWO PENCE 2
£0.38	FIVE PENCE 5	ONE PENCE 1	TWO PENCE 2	TEN PENCE 10	TEN PENCE 10	TEN PENCE 10
£0.23	FIVE PENCE 5	ONE PENCE 1	FIVE PENCE 5	TWO PENCE 2	FIVE PENCE 5	FIVE PENCE 5
£0.16	ONE PENCE 1	ONE PENCE 1	TWO PENCE 2	TEN PENCE 10	ONE PENCE 1	ONE PENCE 1
£0.36	TEN PENCE 10	TEN PENCE 10	ONE PENCE 1	FIVE PENCE 5	FIVE PENCE 5	FIVE PENCE 5
£0.20	FIVE PENCE 5	ONE PENCE 1	TEN PENCE 10	TWO PENCE 2	ONE PENCE 1	ONE PENCE 1

interactiveResources
www.interactive-resources.co.uk