Mystery Money Grid

Can you work out what the missing coins are?

	£2.82	£1.77	£3.20	£0.81	£1.67	£2.77
£2.67		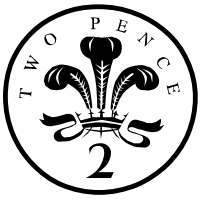		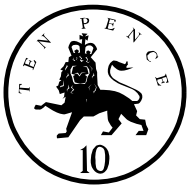	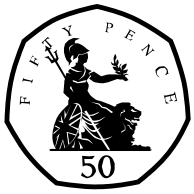	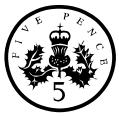
£1.51	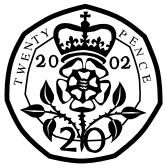	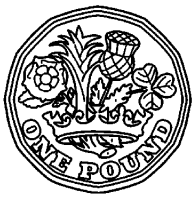	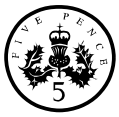	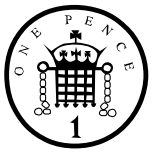		
£3.20	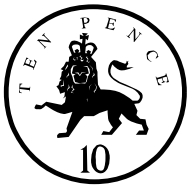	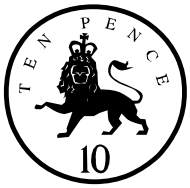		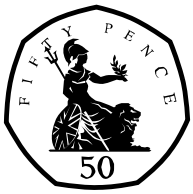	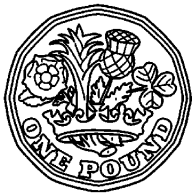	
£2.20	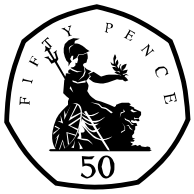		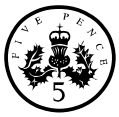	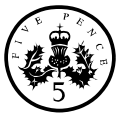	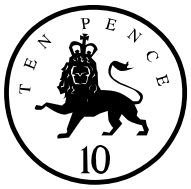	
£0.25	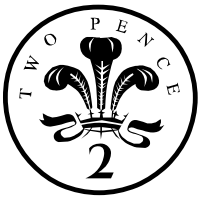			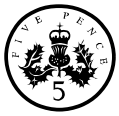	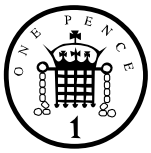	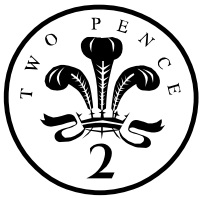
£3.21	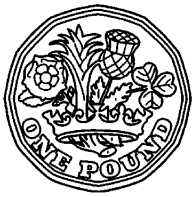	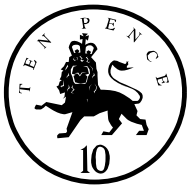		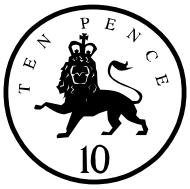		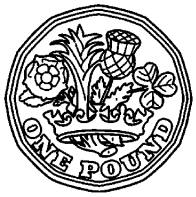

interactiveResources
www.interactive-resources.co.uk

Mystery Money Grid

Can you work out what the missing coins are?

	£2.82	£1.77	£3.20	£0.81	£1.67	£2.77
£2.67	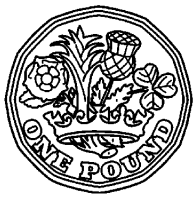	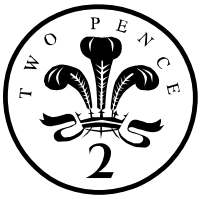	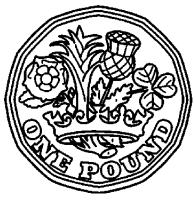	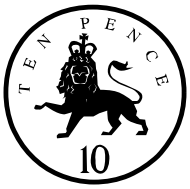	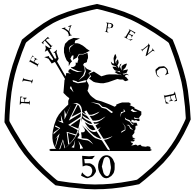	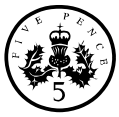
£1.51	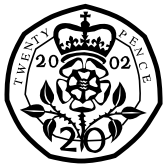	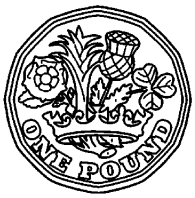	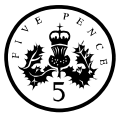	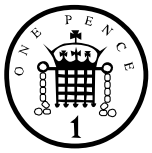	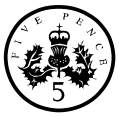	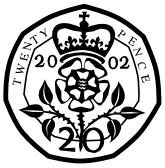
£3.20	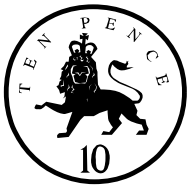	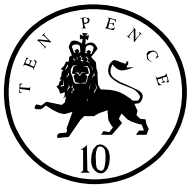	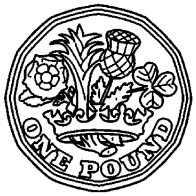	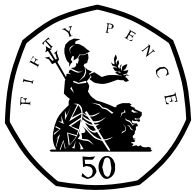	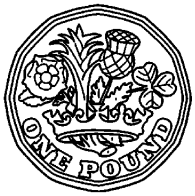	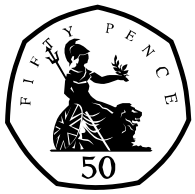
£2.20	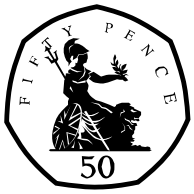	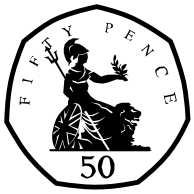	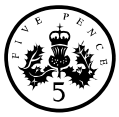	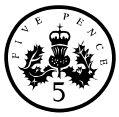	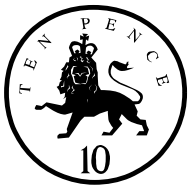	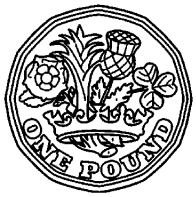
£0.25	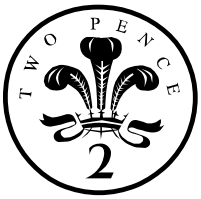	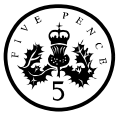	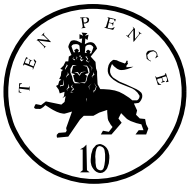	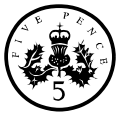	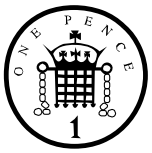	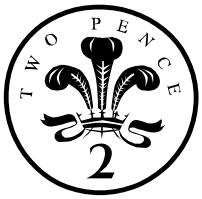
£3.21	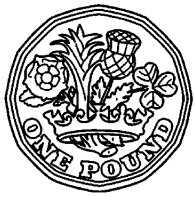	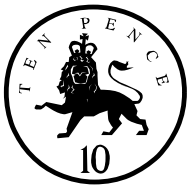	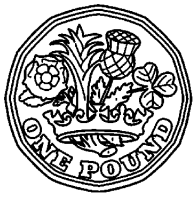	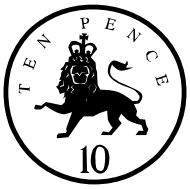	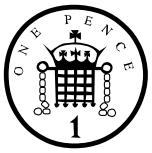	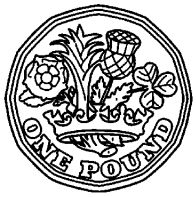

interactiveResources
www.interactive-resources.co.uk